Key Stage 1——worksheet

Write your name here _____

1.

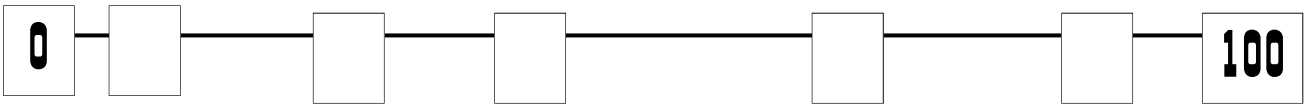

Put these numbers in order on the number line below. Write them into the boxes on the line:

90 45 62 7 23 58

2.

1	2	3	4	5	6	7	8	9	10
11	12	13	14	15	16	17	18	19	20
21	22	23	24	25	26	27	28	29	30
31	32	33	34	35	36	37	38	39	40
41	42	43	44	45	46	47	48	49	50
51	52	53	54	55	56	57	58	59	60
61	62	63	64	65	66	67	68	69	70
71	72	73	74	75	76	77	78	79	80
81	82	83	84	85	86	87	88	89	90
91	92	93	94	95	96	97	98	99	100

Here is a Hundred Square. We can use it to practice counting on and counting back.

We have circled number 55. Count on from 55 in 5s and circle each number in RED.

Now see if you can count back in 2s. Circle each number you count back to in BLUE.

3. See if you can do these calculations. Use the number lines to help you and don't forget to put your biggest number first!

2 + 6 = ☐

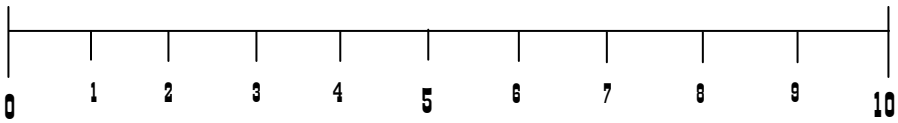

5+ 9 = ☐

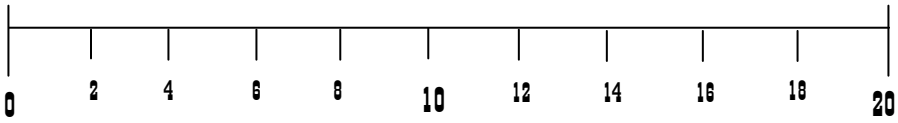

25 + 5 = ☐

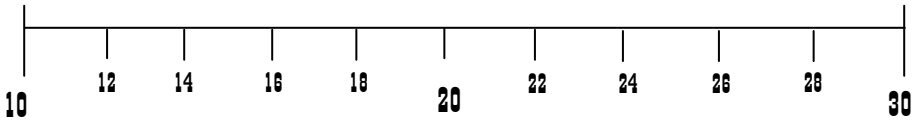

12+ 20 = ☐

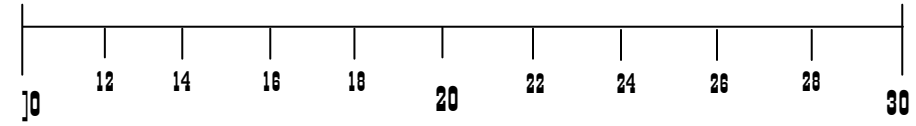

4. Here are some more calculations to try! This time break your numbers up to find the answer. We've done the first one for you to show you what we mean.

	Tens			Units			
12 + 23 =	10	+	20	and	2	+	3	=	35
24 + 13 =		+		and		+		=	
51 + 27 =		+		and		+		=	

Now try taking away...

	Tens			Units			
37 - 25 =				and		-		=	

An even number is a number you can split into pairs. See if you can sort these odd numbers and even numbers into the right circle below:

6 11 1 14 3 8

15 22 33

Put Odd Numbers here

Put Even Numbers here

Quick fire questions:

Which is the biggest number? 395 or 402 Circle your answer

What is 25 - 11 ? _____

Which of these is an odd number? 46 8 21 60 Circle your answer